NAME _____ DATE _____

ADDITION MADE EASY

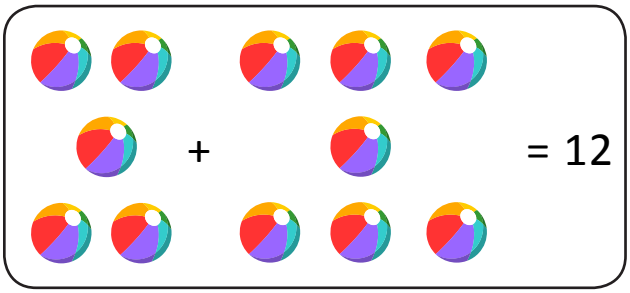

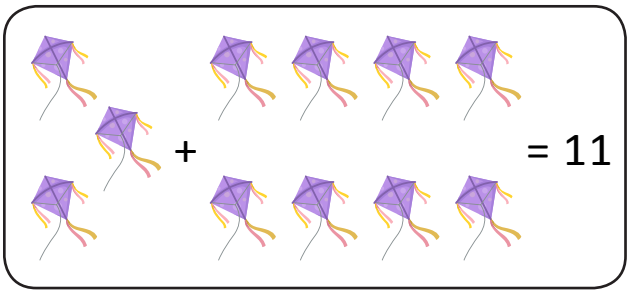

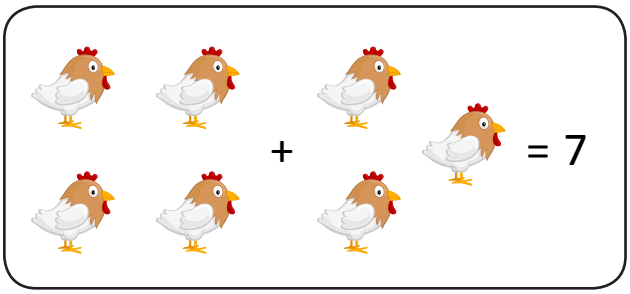

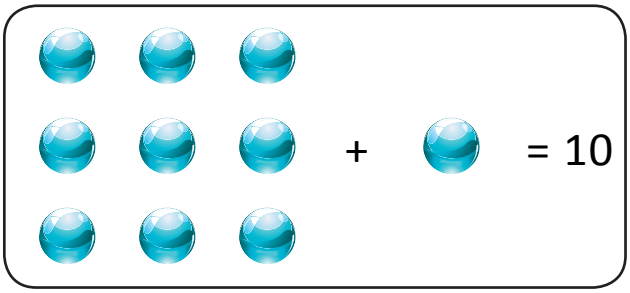

Study the following example and match the remaining correctly.

9 more than 1

4 more than 3

5 more than 7

3 more than 8

edubuzzkids.com © 2015. All Rights Reserved.